Properties of 2D Shapes

quadrilateral	triangle	irregular	octagon	regular	hexagon	pentagon
parallelogram	rhombus	equilateral	trapezium	isosceles	scalene	heptagon

1) Name these 2D shapes.

a) 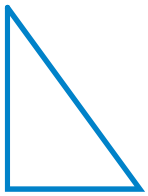	b) 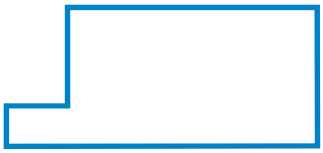	c) 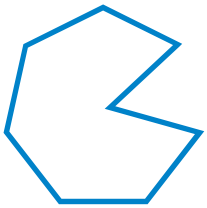
d) 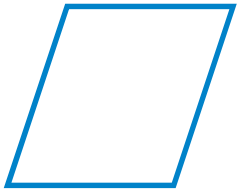	e) 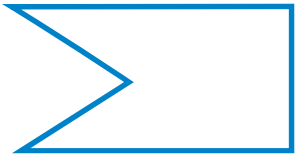	f) 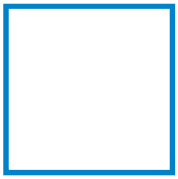

2) Name these 2D shapes. Then, colour each internal angle to identify acute, obtuse and right angles.

blue	red	green	purple
acute angles	obtuse angles	right angles	right angles

a) 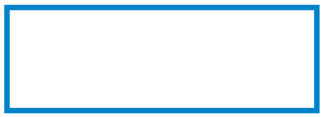	b) 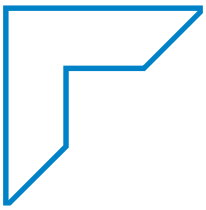	c) 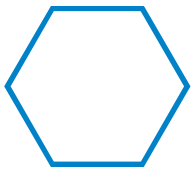
d) 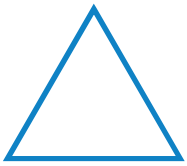	e) 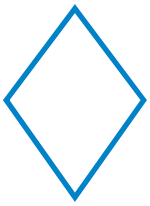	f) 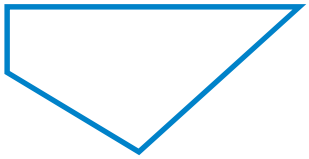

visit twinkl.com